Fractions of a group or set

Grade 1 Fractions Worksheet

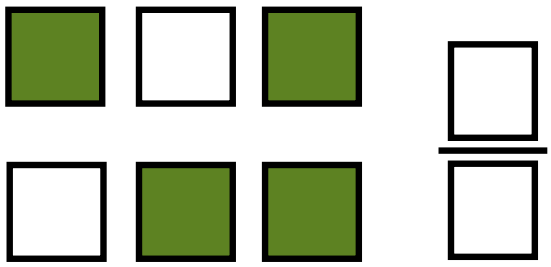

What fraction of the squares are white?

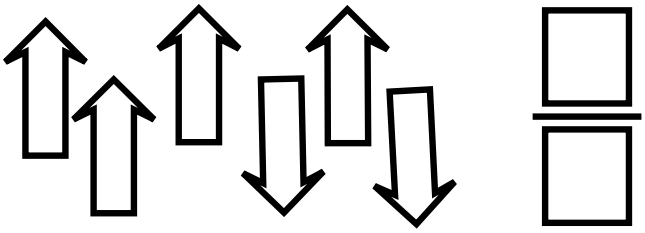

What fraction of the arrows point up?

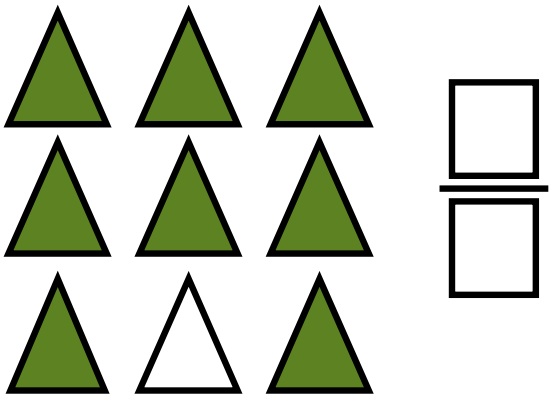

What fraction of the triangles are green?

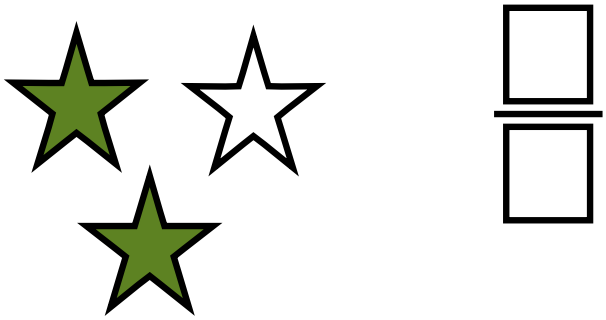

What fraction of the stars are white?

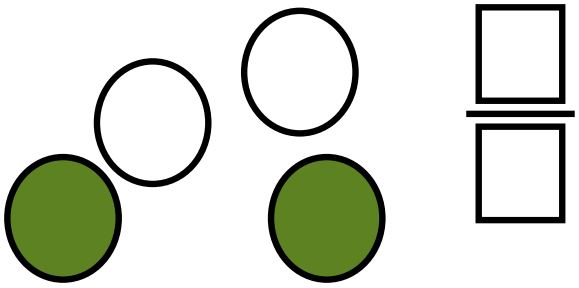

What fraction of the circles are green?

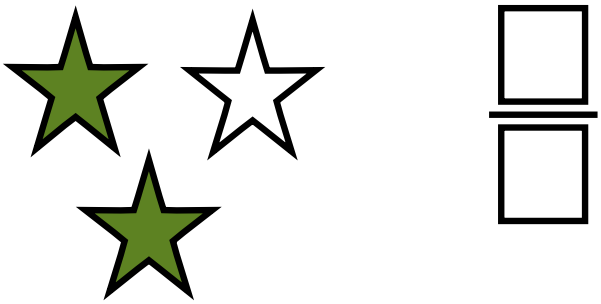

What fraction of the stars are green?

Fractions of a group or set

Grade 1 Fractions Worksheet

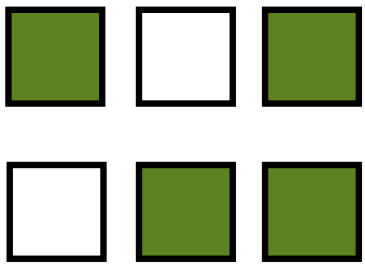

What fraction of the squares are white?

$\frac{2}{6}$

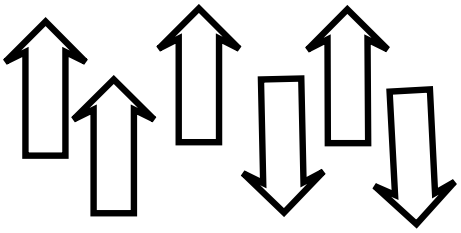

What fraction of the arrows point up?

$\frac{4}{6}$

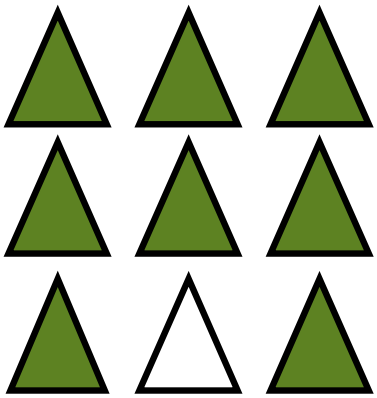

What fraction of the triangles are green?

$\frac{8}{9}$

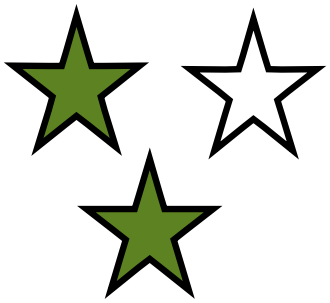

What fraction of the stars are white?

$\frac{1}{3}$

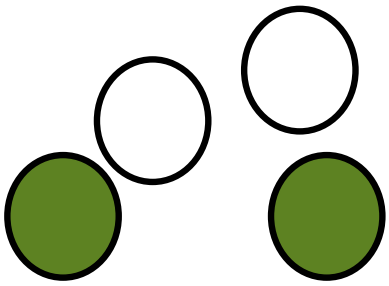

What fraction of the circles are green?

$\frac{2}{4}$

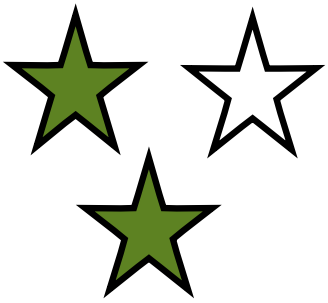

What fraction of the stars are green?

$\frac{2}{3}$